MISSING NUMBERS

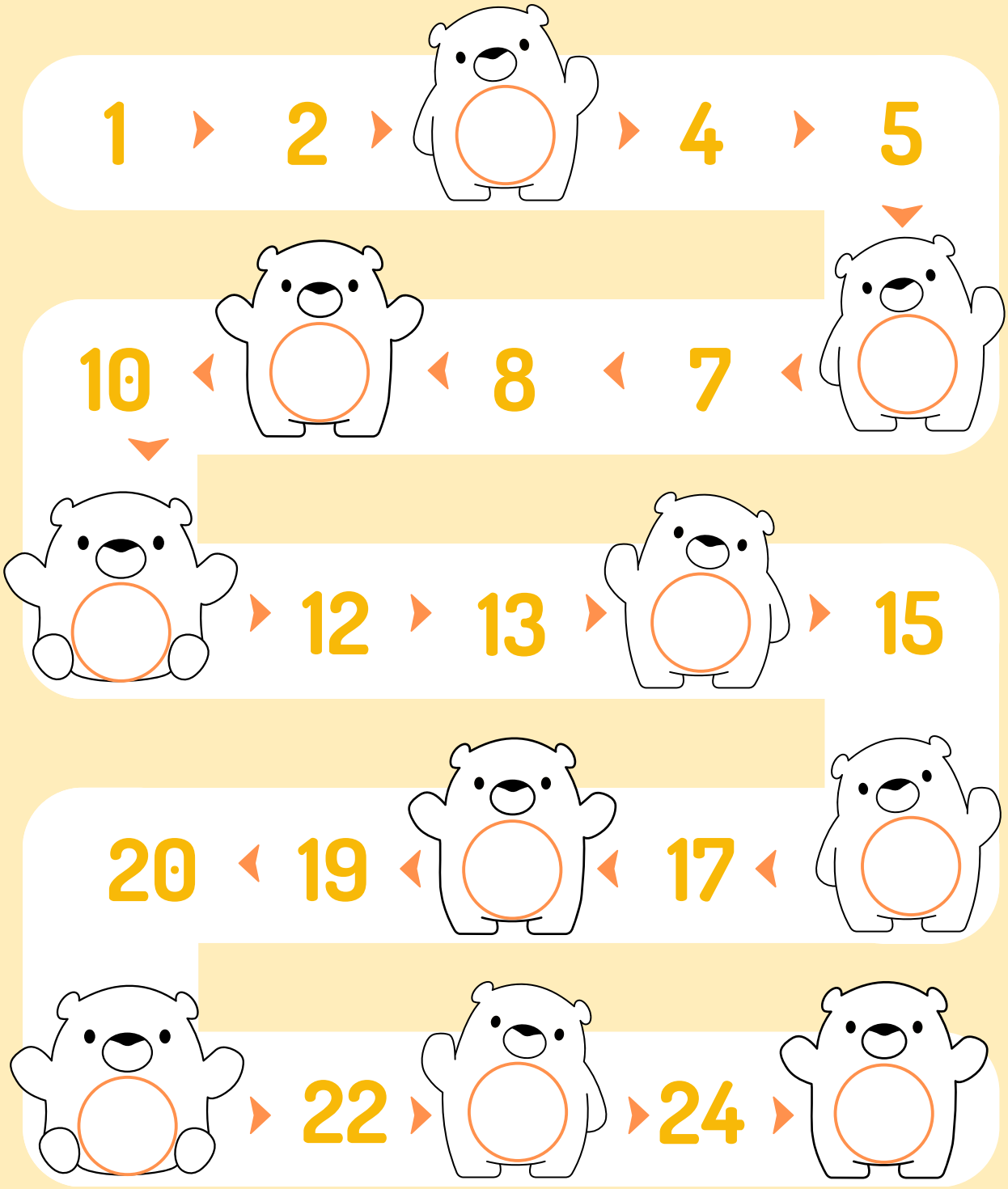

Write the missing numbers in the blanks.

NurseriesAndSchools.org
Explore ★ Empower ★ Decide