NurseriesAndSchools.org
Explore ★ Empower ★ Decide

Math Challenge

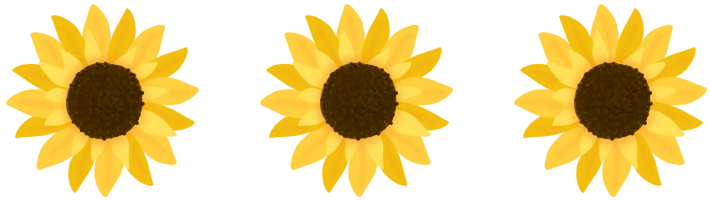

How many flowers are there?

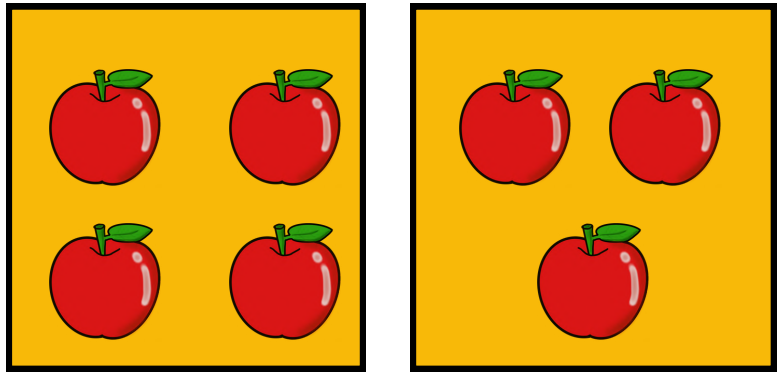

Which box has more apples in it?

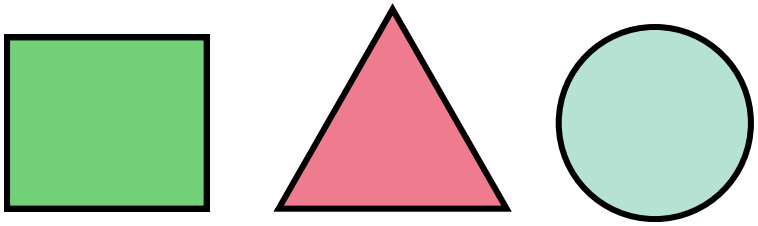

Which shape is a square?

NurseriesAndSchools.org
Explore Empower Decide

Look at this shape:

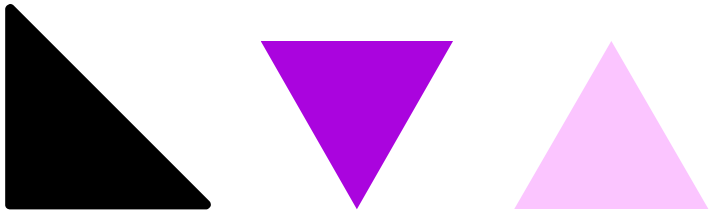

Which of these is the same?

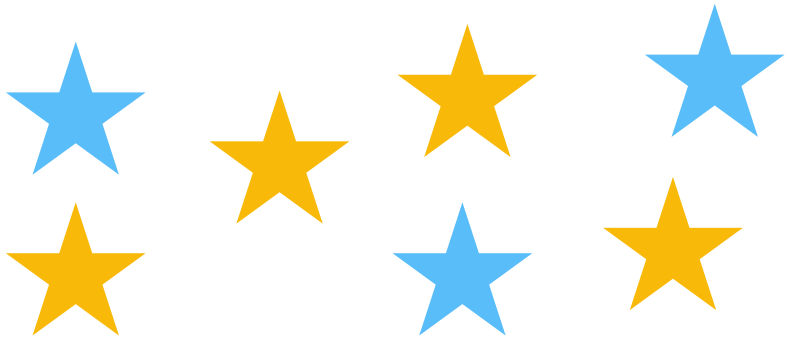

Are there fewer yellow stars or blue?

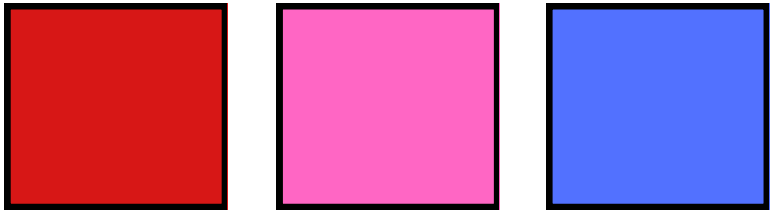

What color square is in the middle?

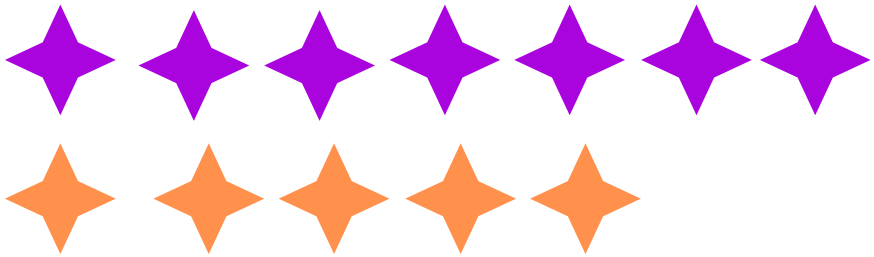

Which row shows 7 stars?

NurseriesAndSchools.org
Explore ★ Empower ★ Decide

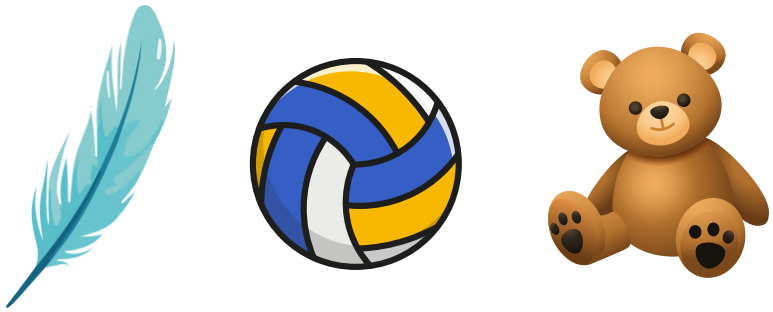

Which is the lightest?

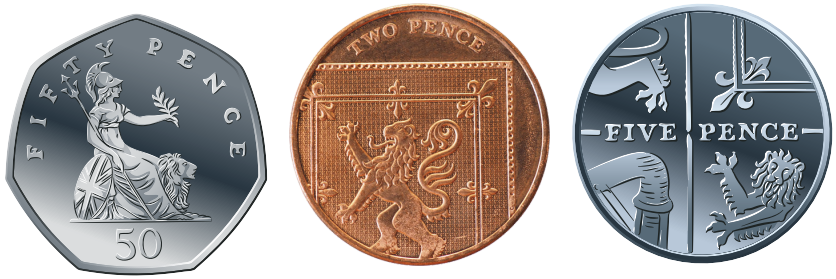

Which coin is worth 5p?

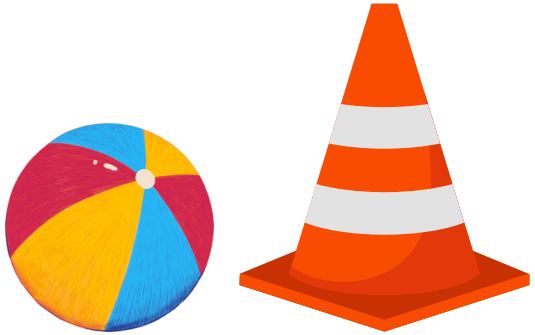

Is the ball to the left or the right of the cone?

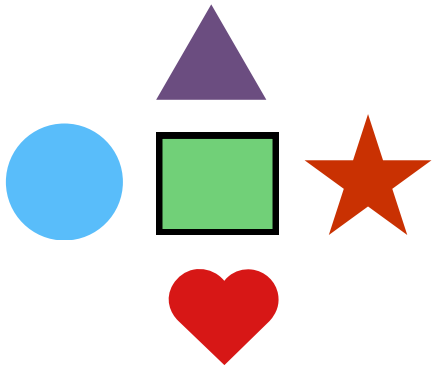

Which shape is below the square?