How many farm animals can you count?

Count how many farm animals you can see and circle the correct number

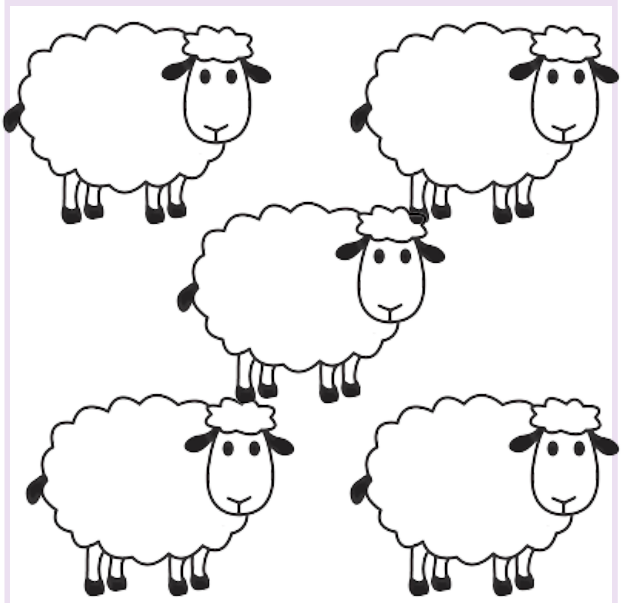

4 1 5 2

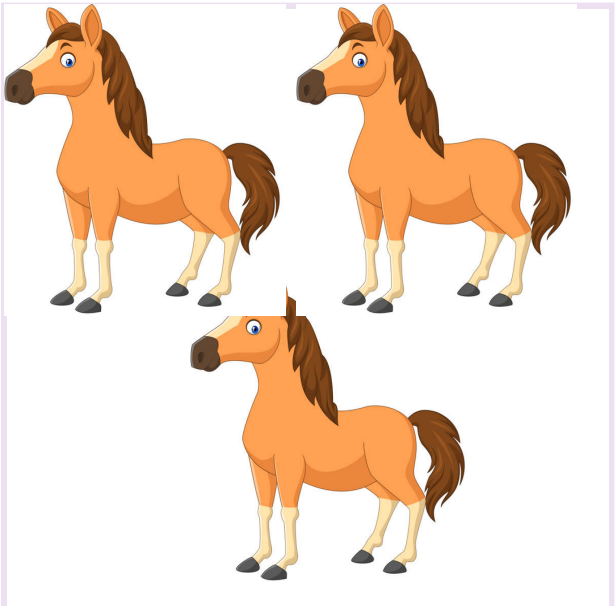

6 3 5 7

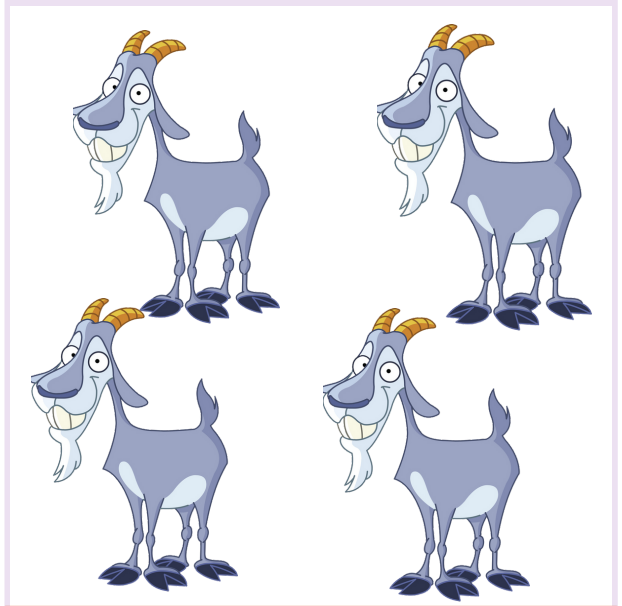

2 1 5 4

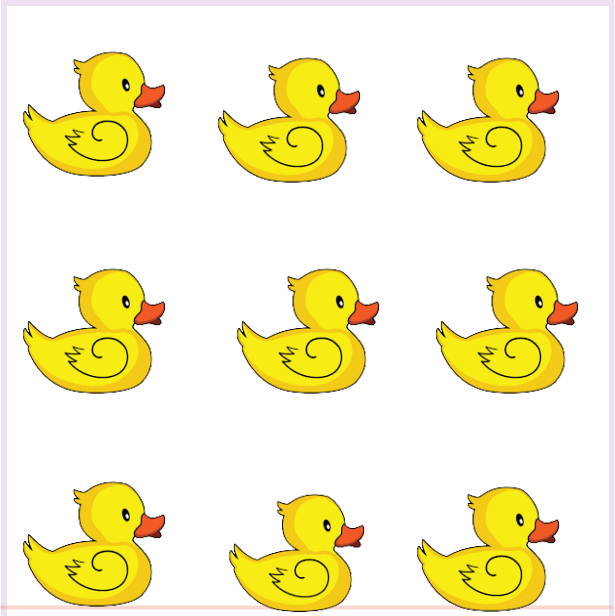

8 7 9 3

NurseriesAndSchools.org
Explore ★ Empower ★ Decide

How many farm animals can you count?

Count how many farm animals you can see and circle the correct number

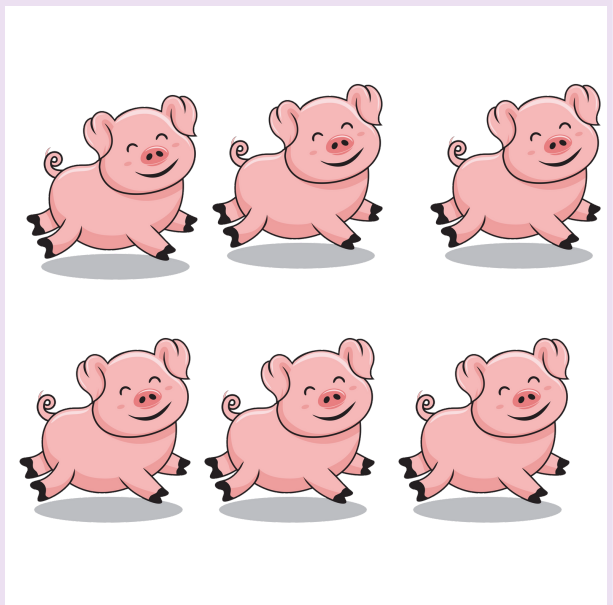

4 6 5 2

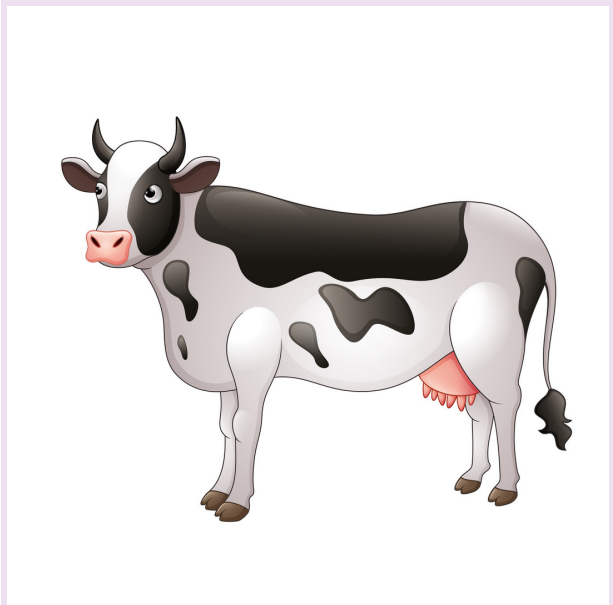

6 3 5 1

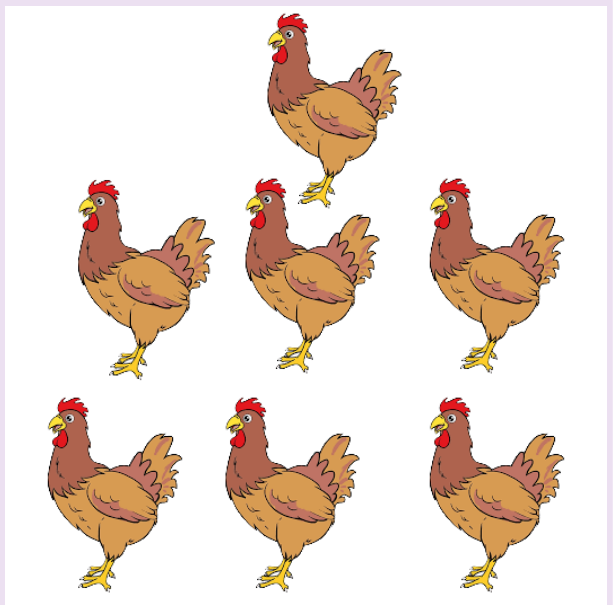

1 7 3 4

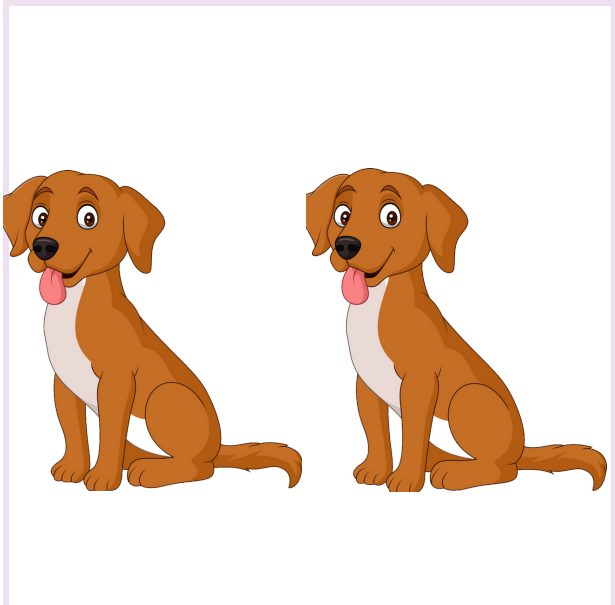

8 2 9 3

NurseriesAndSchools.org
Explore Empower Decide

How many farm animals can you count?

Count how many farm animals you can see and circle the correct number

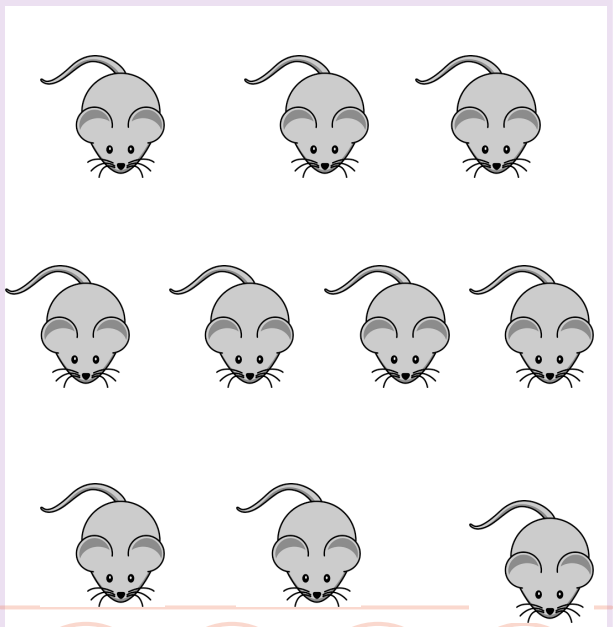

10 8 5 9

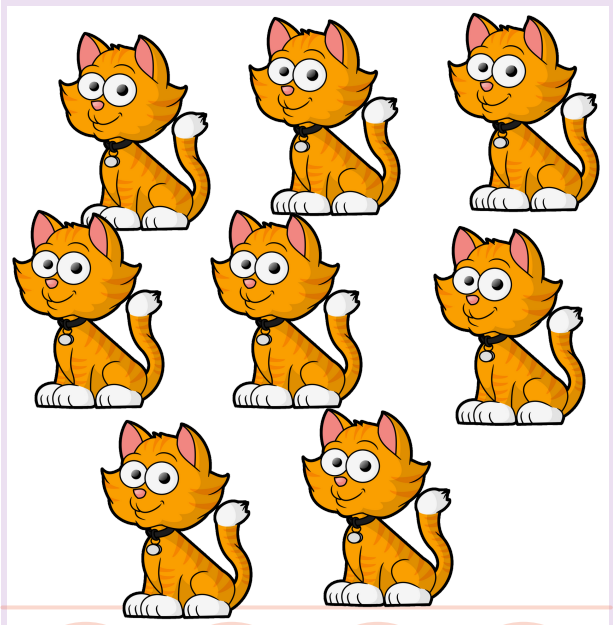

6 7 9 8

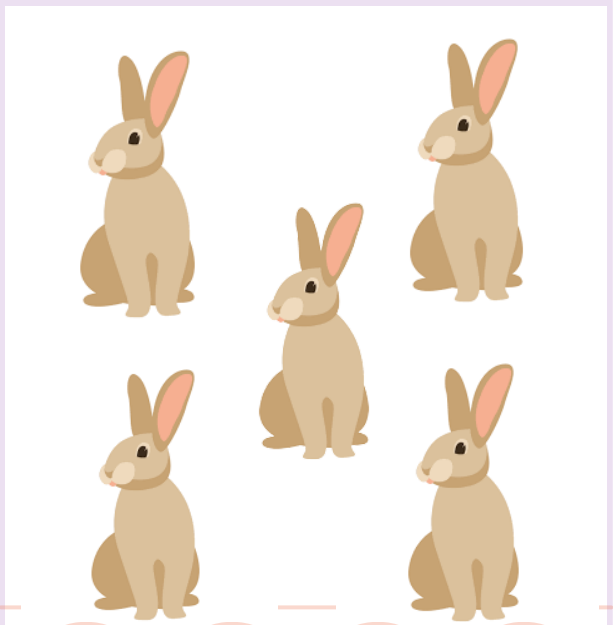

2 5 3 4

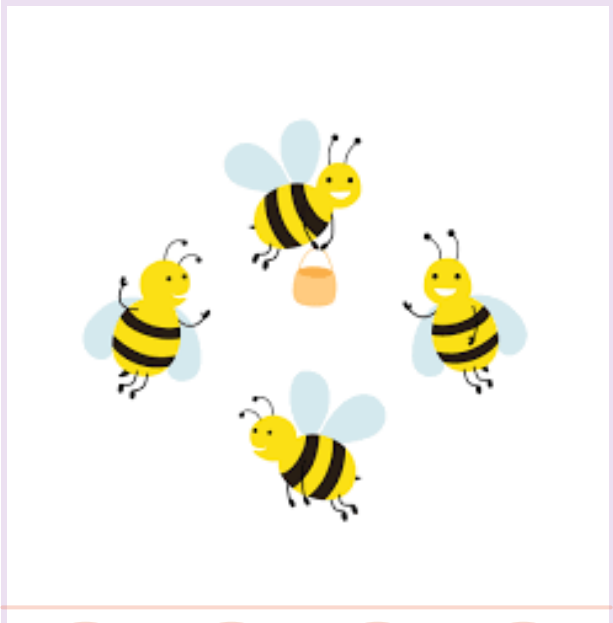

1 4 2 3

NurseriesAndSchools.org
Explore Empower Decide