Writing Decimals

Write the decimal that is shaded.

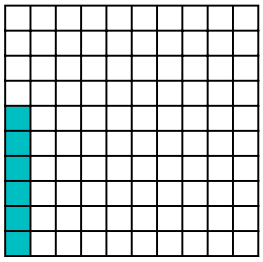

_____

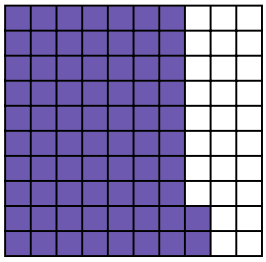

_____

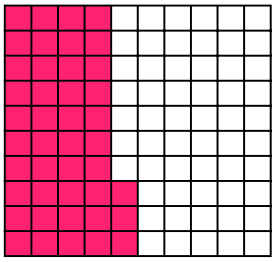

_____

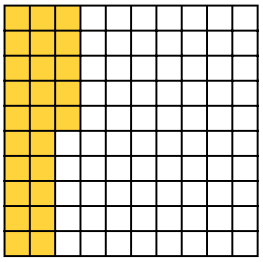

_____

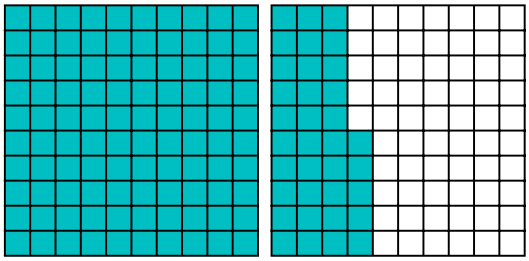

_____

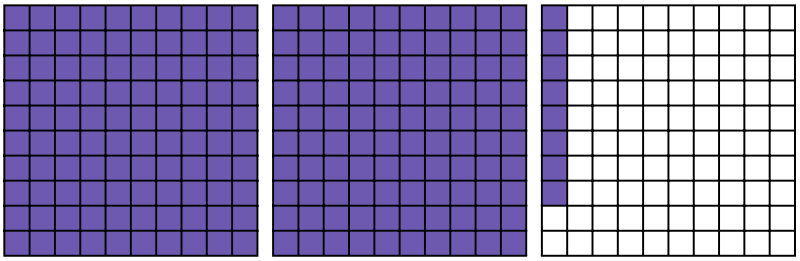

_____

1. thirty-three hundredths _____
2. eight and fifty-nine hundredths _____
3. one hundred and one hundredth _____
4. sixteen and nineteen hundredths _____
5.

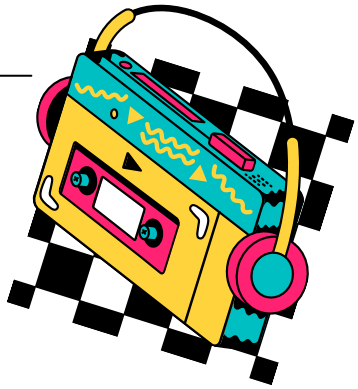

one and eleven hundredths _____

NurseriesAndSchools.org
Explore ★ Empower ★ Decide