NurseriesAndSchools.org
Explore ★ Empower ★ Decide

Count and subtract.

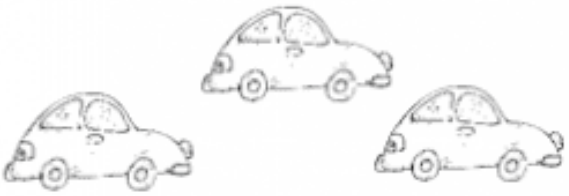

3 - 1 = ☐

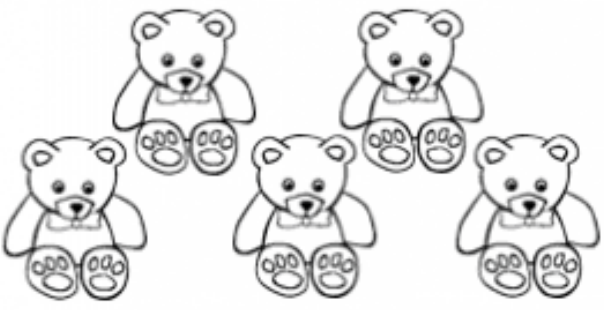

5 - 3 = ☐

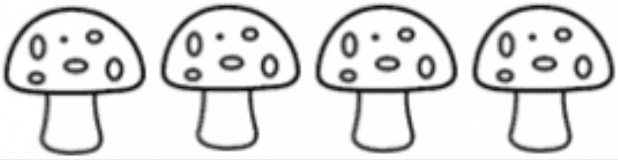

4 - 2 = ☐

Count the fingers and subtract the number.

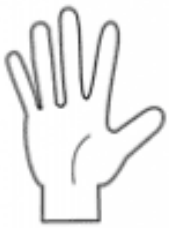

- 2 = ☐

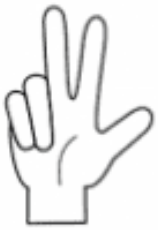

- 2 = ☐

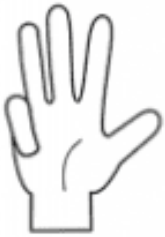

- 3 = ☐

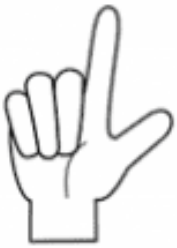

- 2 = ☐

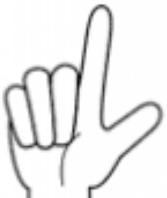

- 1 = ☐

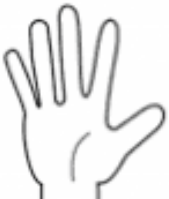

- 4 = ☐