Name _____ **Date** _____

FRUIT GRAPH

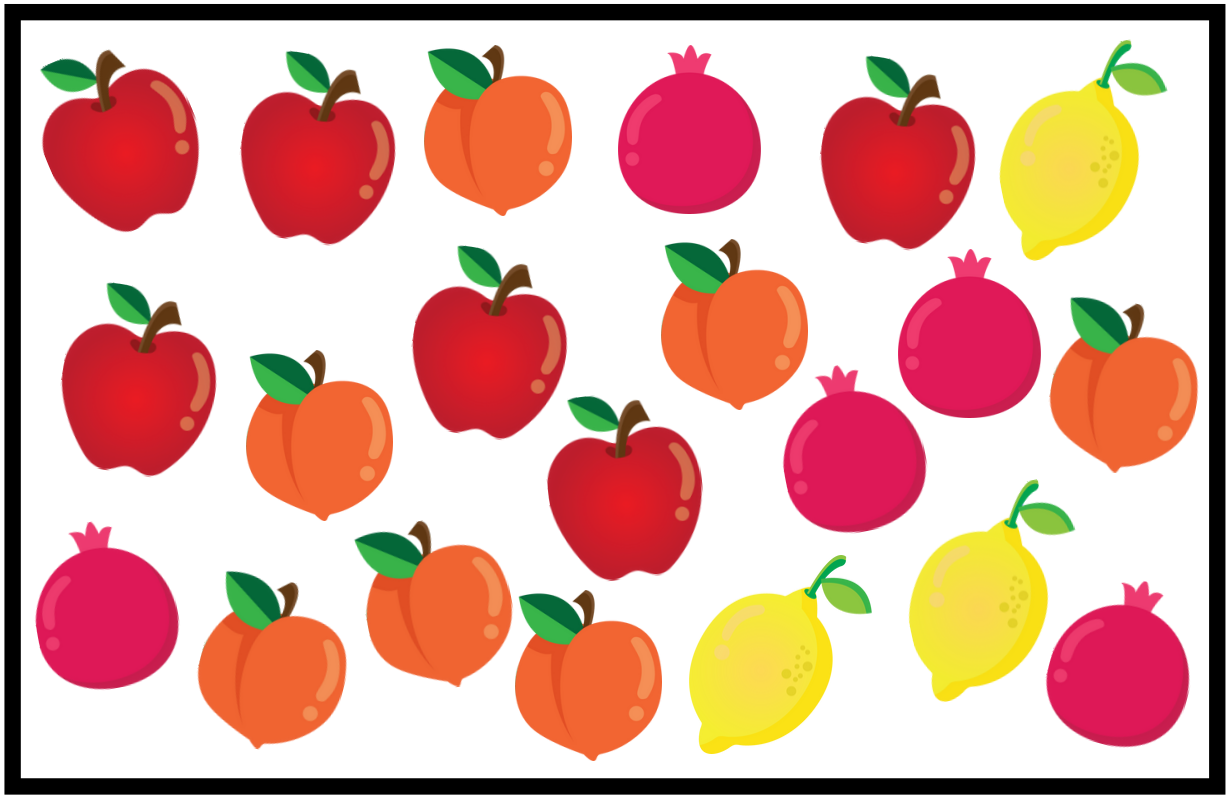

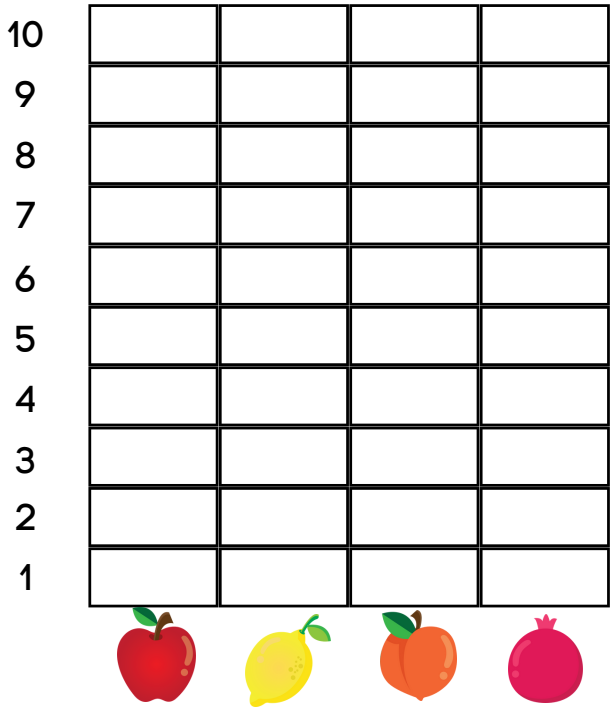

Find and graph the items listed. Then answer the questions below.

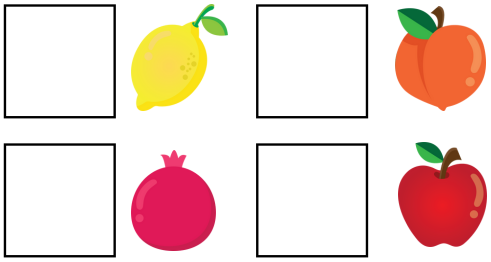

How many of each?

Which item did you find the most of?

_____

Which item did you find the least of?

_____

NurseriesAndSchools.org
Explore ★ Empower ★ Decide