Maths Worksheet

2-

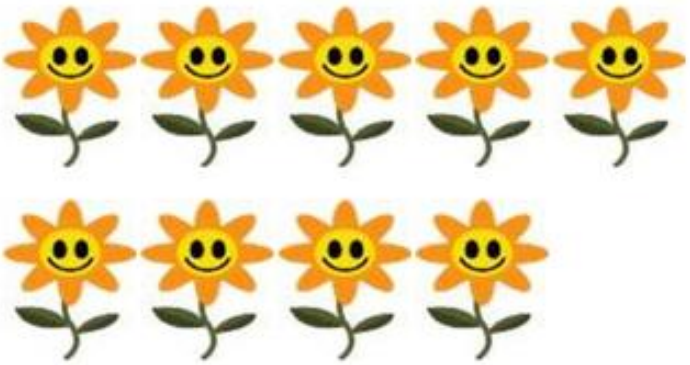

How many flowers?

3-

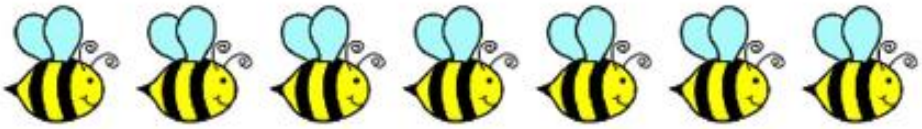

Count the bees and circle the correct number of bees?

7 4 6 9

4-

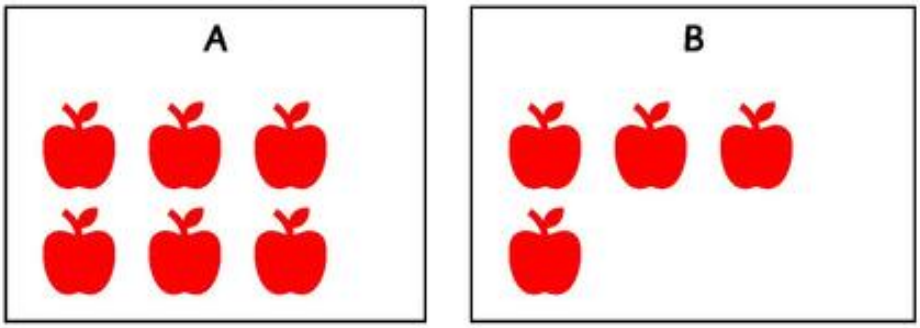

Which set has more apples?

Set

5- Which number is one more than the following numbers?

7 _____ 9 _____ 2 _____

6- Which number is one less the following numbers?

5_____ 4_____ 10_____

NurseriesAndSchools.org
Explore Empower Decide