Platinum Jubilee Subtraction within 20

Write the answers in the circles.

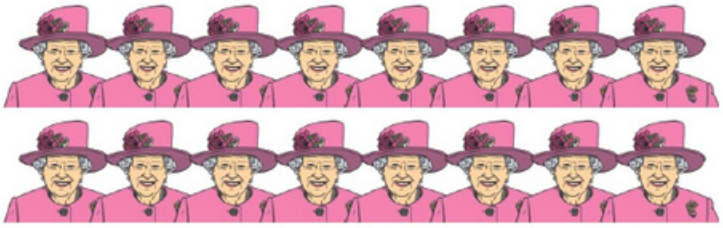

- 14 =

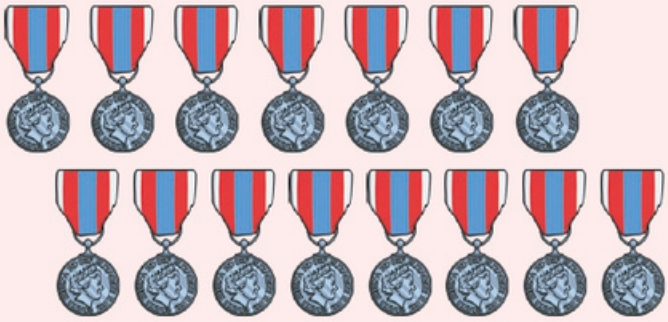

- 12 =

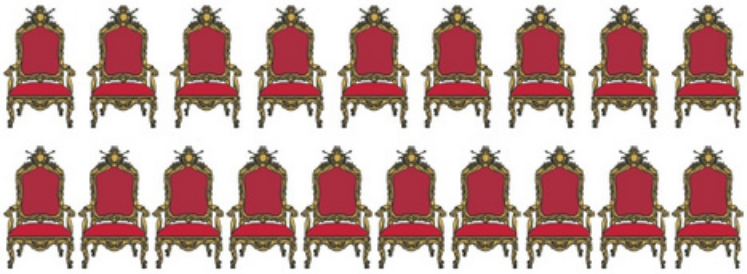

- 15 =

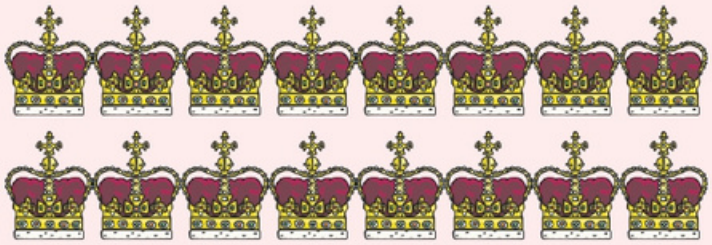

- 11 =

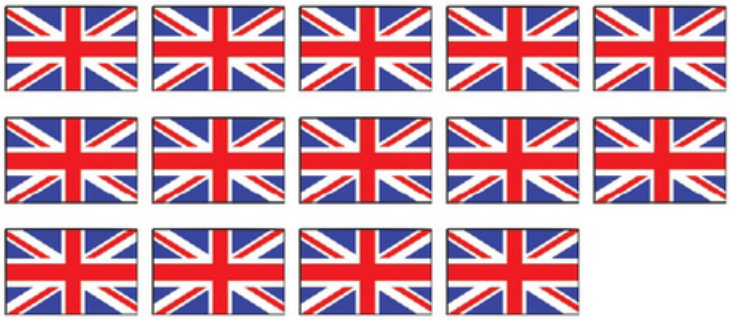

- 8 =

NurseriesAndSchools.org
Explore ★ Empower ★ Decide